Cambridge International AS & A Level

Cambridge International Examinations
Cambridge International Advanced Subsidiary and Advanced Level

GEOGRAPHY **9696/21**

Paper 2 Advanced Physical Options **May/June 2015**

INSERT

1 hour 30 minutes

3656648380-I

READ THESE INSTRUCTIONS FIRST

This Insert contains all the Figures and the Photograph referred to in the questions.

This document consists of **5** printed pages and **3** blank pages.

DC (CW/JG) 95981/2
© UCLES 2015

CAMBRIDGE International Examinations

https://xtremepape.rs/

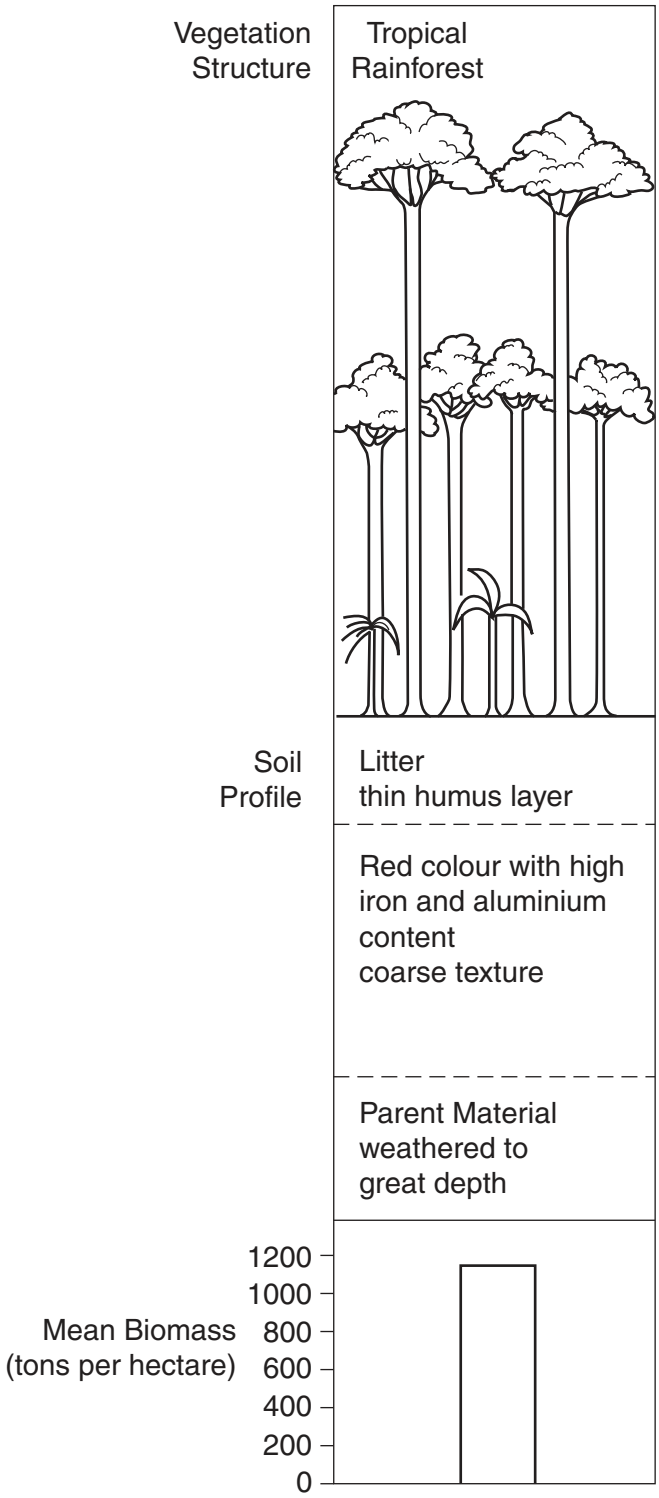

Fig. 1 for Question 2

The vegetation structure, soil profile and biomass of the tropical rainforest

https://xtremepape.rs/

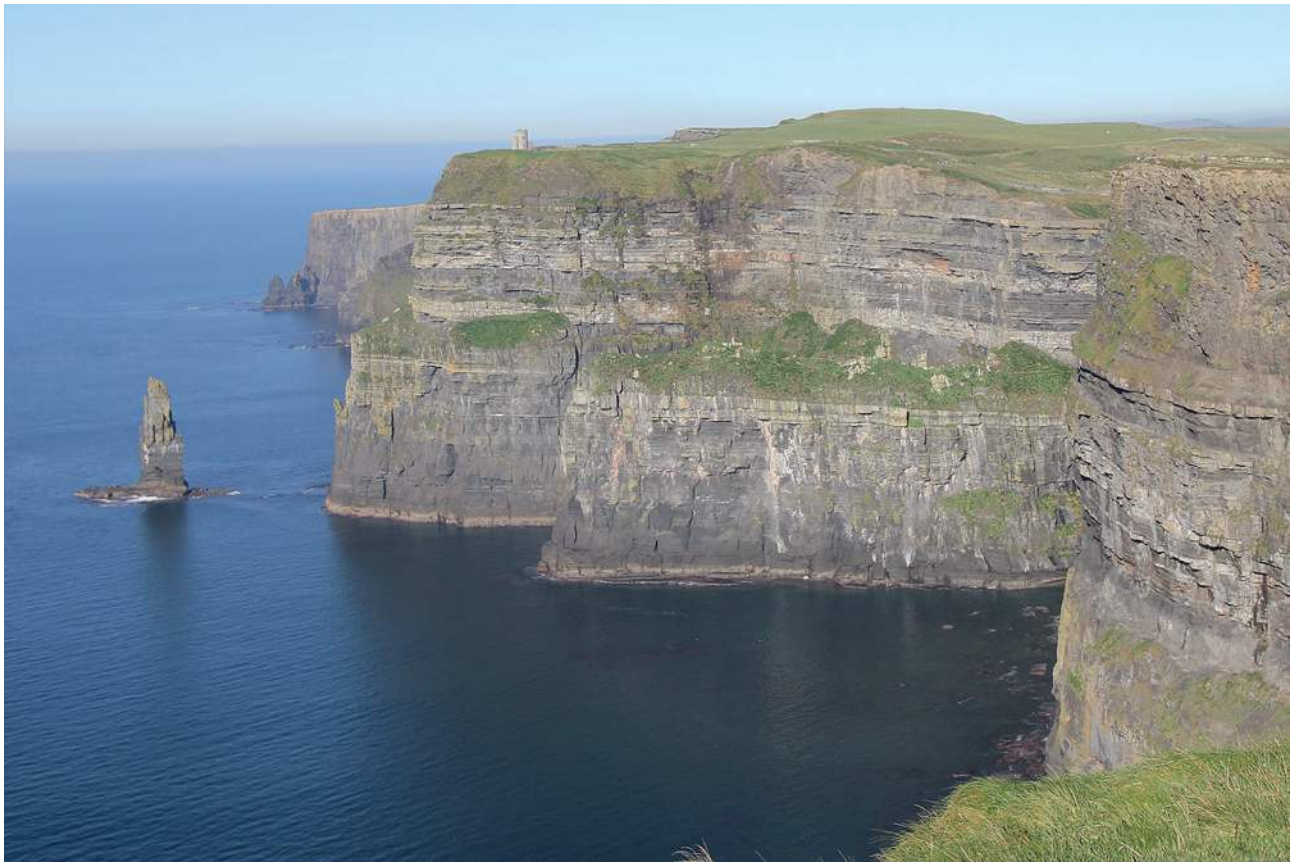

Photograph A for Question 4

Some landforms along a stretch of coastline

© UCLES 2015

https://xtremepape.rs/

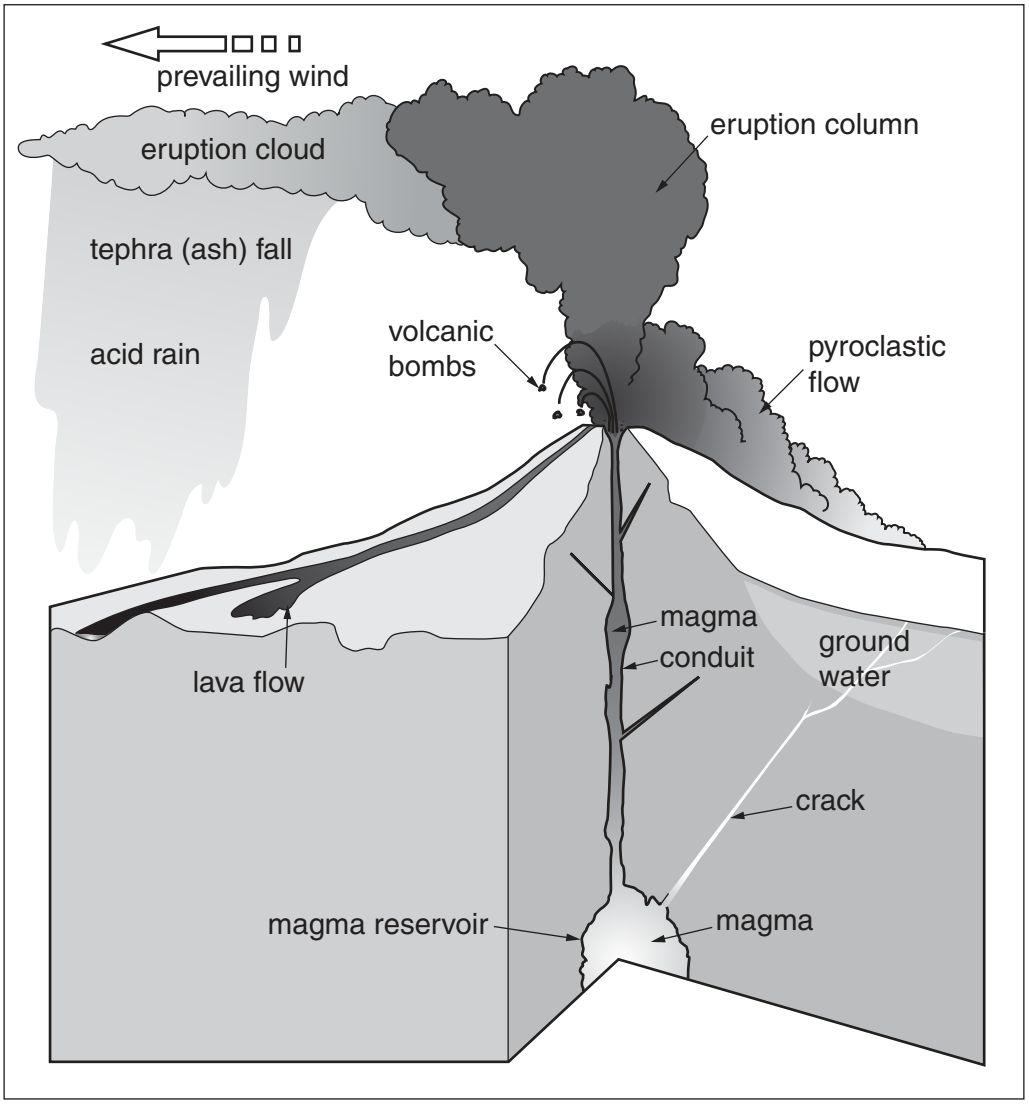

Fig. 2 for Question 6

Materials erupted from a volcano

https://xtremepape.rs/

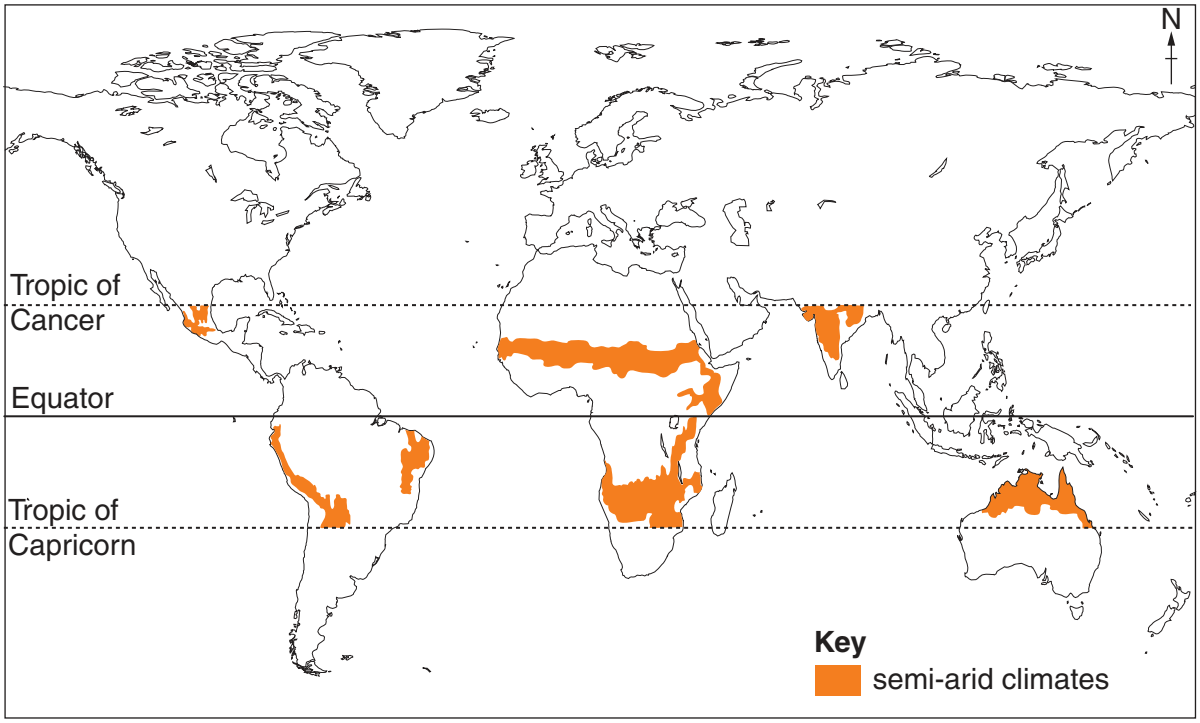

Fig. 3 for Question 8

The distribution of semi-arid climates in the tropics

https://xtremepape.rs/

BLANK PAGE

https://xtremepape.rs/

BLANK PAGE

https://xtremepape.rs/

BLANK PAGE

Permission to reproduce items where third-party owned material protected by copyright is included has been sought and cleared where possible. Every reasonable effort has been made by the publisher (UCLES) to trace copyright holders, but if any items requiring clearance have unwittingly been included, the publisher will be pleased to make amends at the earliest possible opportunity.

To avoid the issue of disclosure of answer-related information to candidates, all copyright acknowledgements are reproduced online in the Cambridge International Examinations Copyright Acknowledgements Booklet. This is produced for each series of examinations and is freely available to download at www.cie.org.uk after the live examination series.

Cambridge International Examinations is part of the Cambridge Assessment Group. Cambridge Assessment is the brand name of University of Cambridge Local Examinations Syndicate (UCLES), which is itself a department of the University of Cambridge.

© UCLES 2015

https://xtremepape.rs/